Name_____ Surname_____ Class_____ No.___

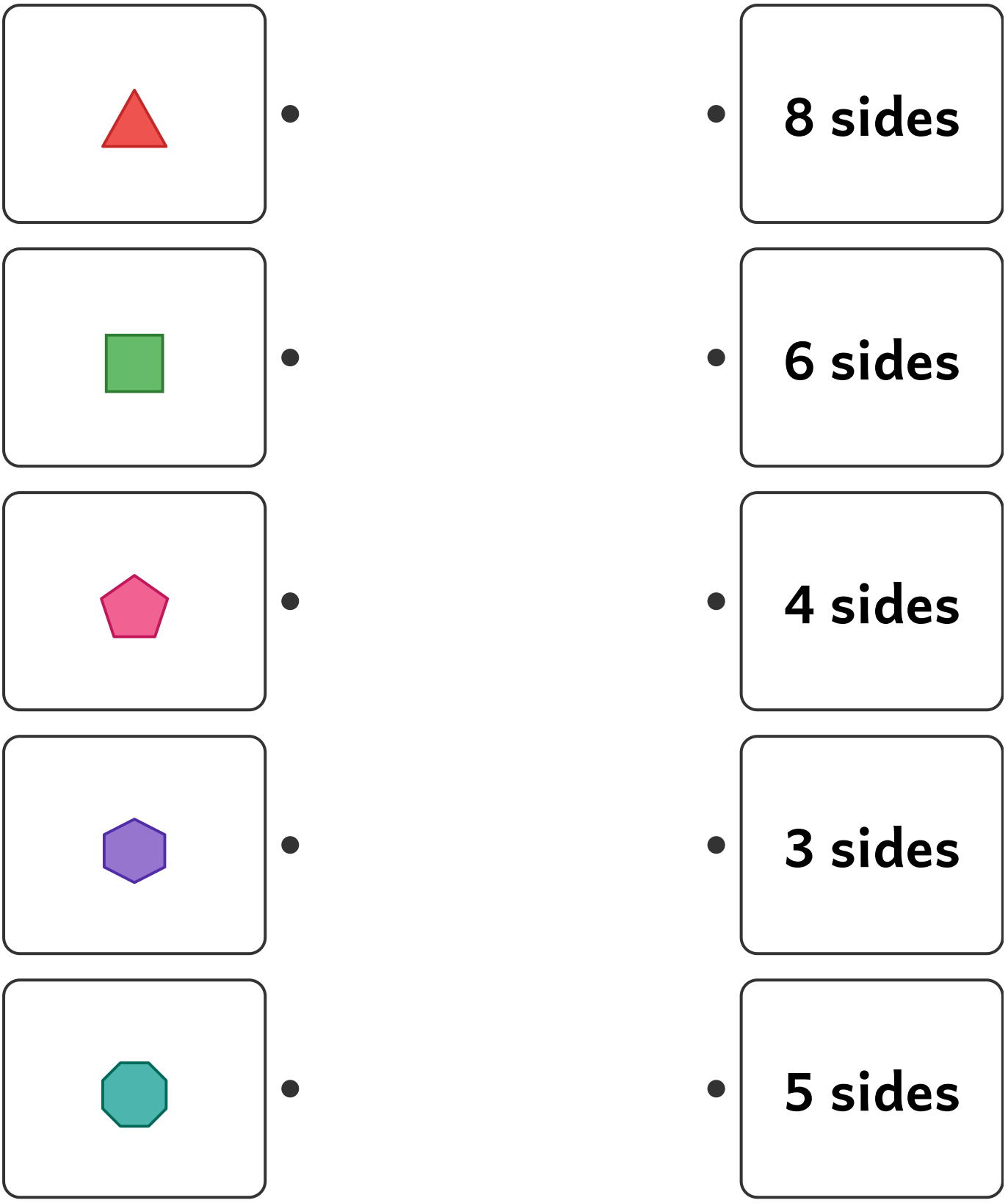

Draw a line to match each shape with its correct number of sides.

Made with ❤ for kids' learning — kidsmathic.com