Name_____ Surname_____ Class_____ No.___

Circle ○ the correct answer.

1	How many in total? 🍎🍎🍎🍎 + 🍎🍎	6	7
		8	9
2	How many in total? 🎈🎈🎈🎈🎈 + 🎈🎈🎈	7	8
		9	10
3	How many in total? 🚗🚗🚗 + 🚗🚗🚗🚗	6	7
		8	9
4	How many in total? 🌼🌼🌼🌼🌼 + 🌼🌼🌼🌼	8	9
		10	7
5	How many in total? 🌟🌟🌟🌟🌟 + 🌟🌟🌟🌟🌟	9	8
		10	7