Name_____ Surname_____ Class_____ No.___

Circle the correct answer

1	**Which one is *a* circle?**	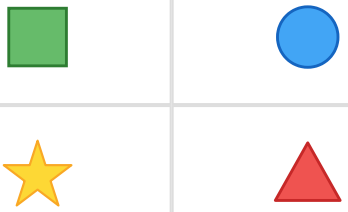
2	**Which one is *a* triangle?**	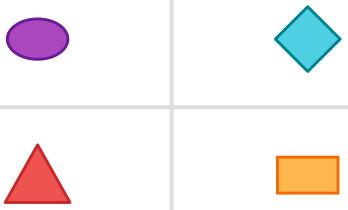
3	**Which one is *a* square?**	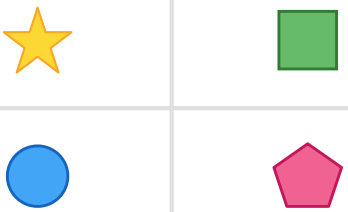
4	**Which one is *a* star?**	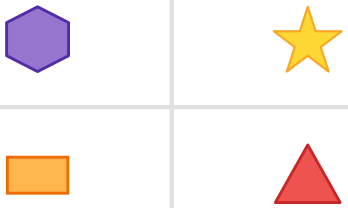
5	**Which one is *a* rectangle?**	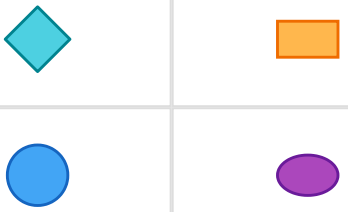